Tuesday 20.10.20

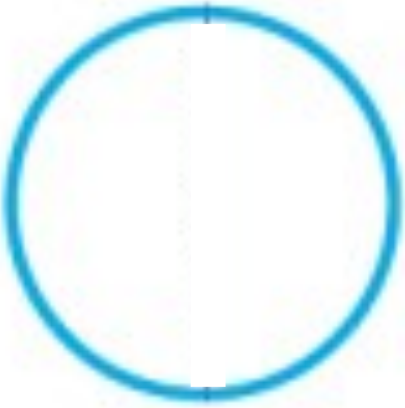

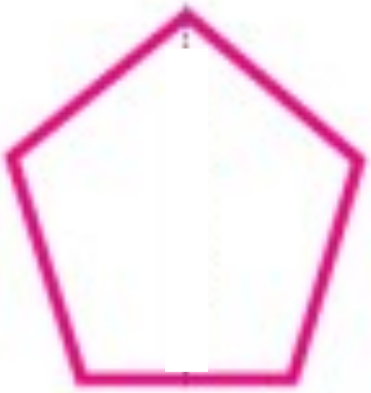

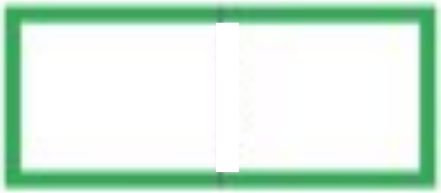

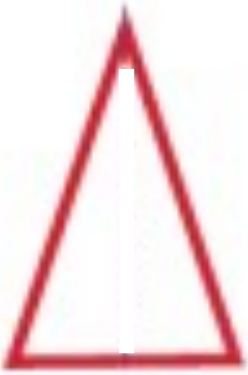

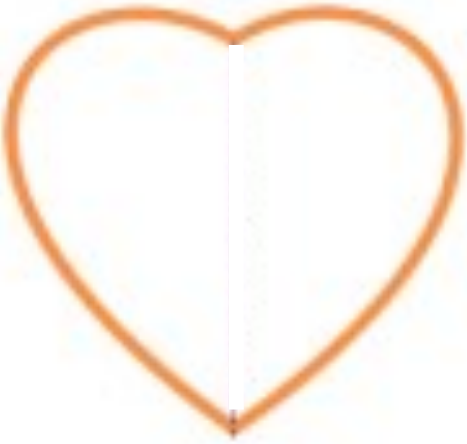

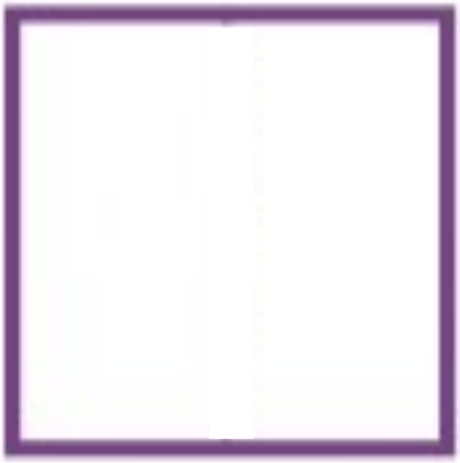

Finding horizontal and vertical lines of symmetry

Tuesday 20.10.20

Extra Spicy

Horizontal line of symmetry	Vertical line of symmetry	Horizontal and vertical lines of symmetry
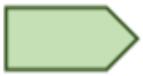	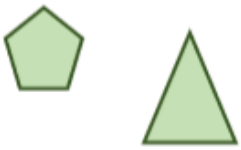	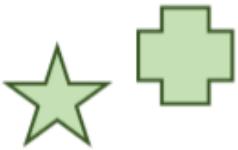

Eva completes the table by drawing shapes.

Can you spot and correct her mistake?

Tuesday 20.10.20

Extra Spicy

Horizontal line of symmetry	Vertical line of symmetry	Horizontal and vertical lines of symmetry
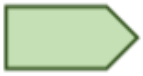	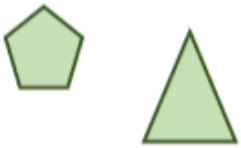	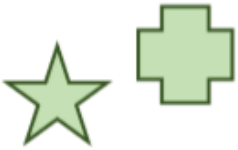

Eva completes the table by drawing shapes.

Can you spot and correct her mistake?

M

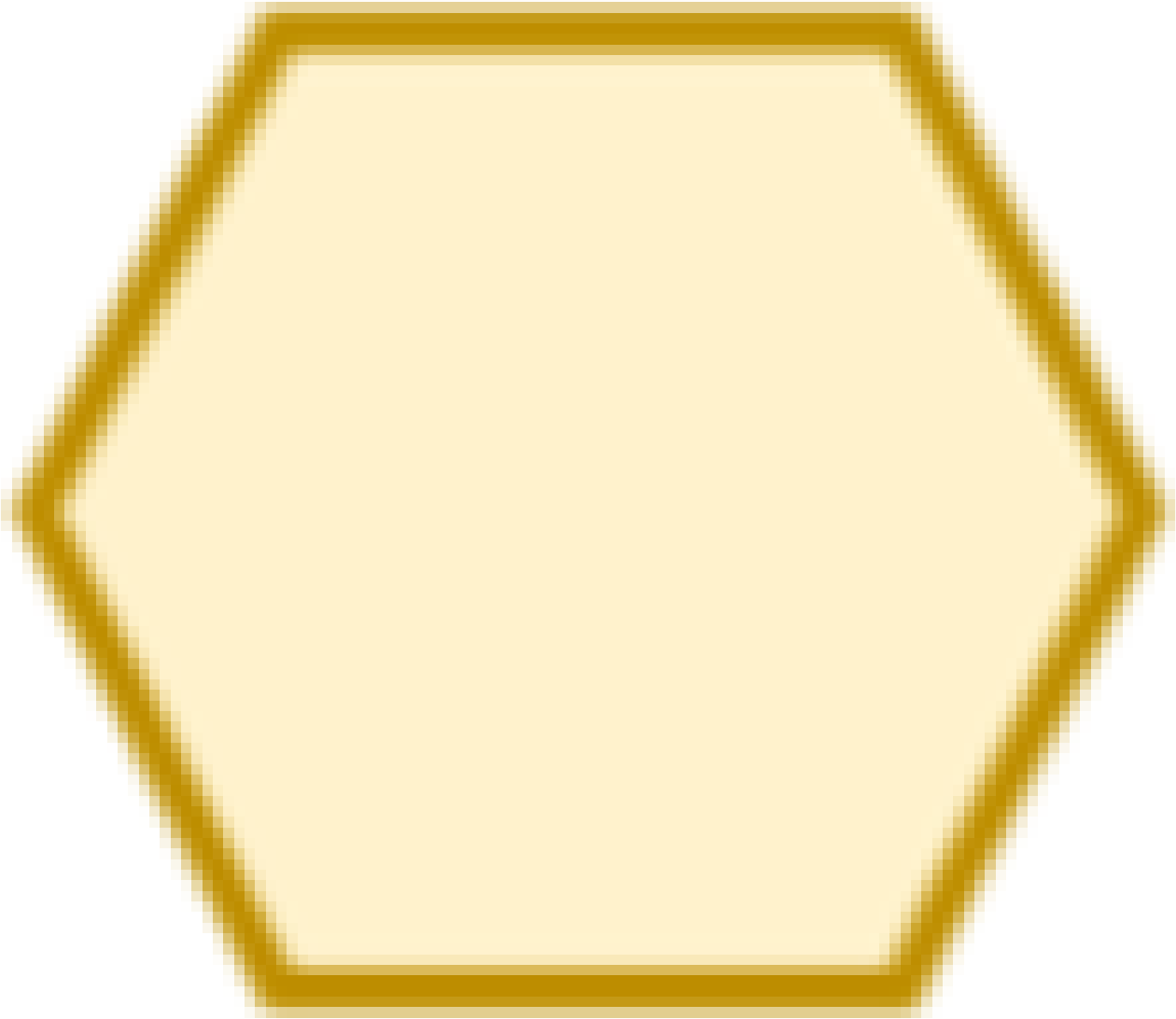

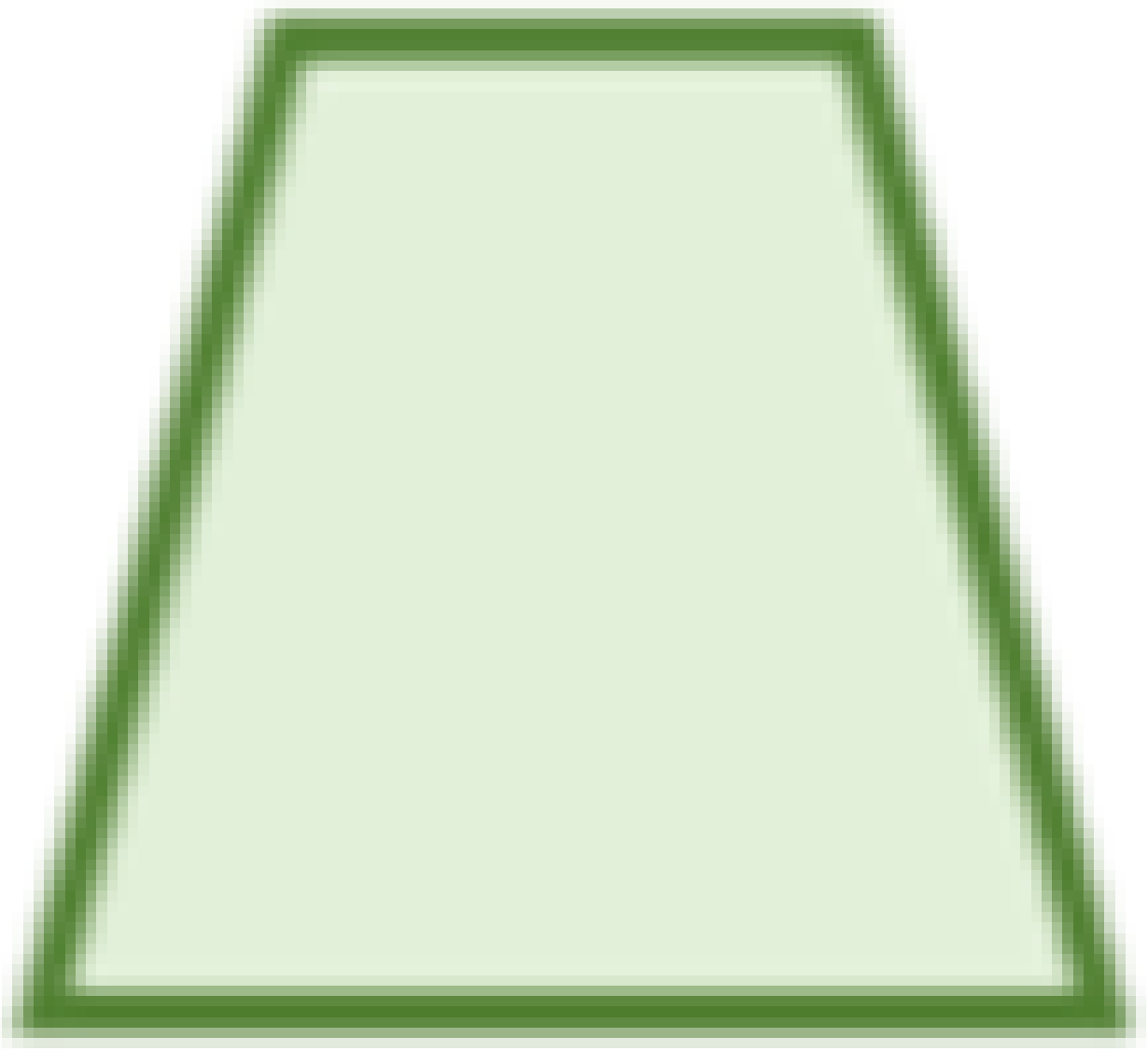

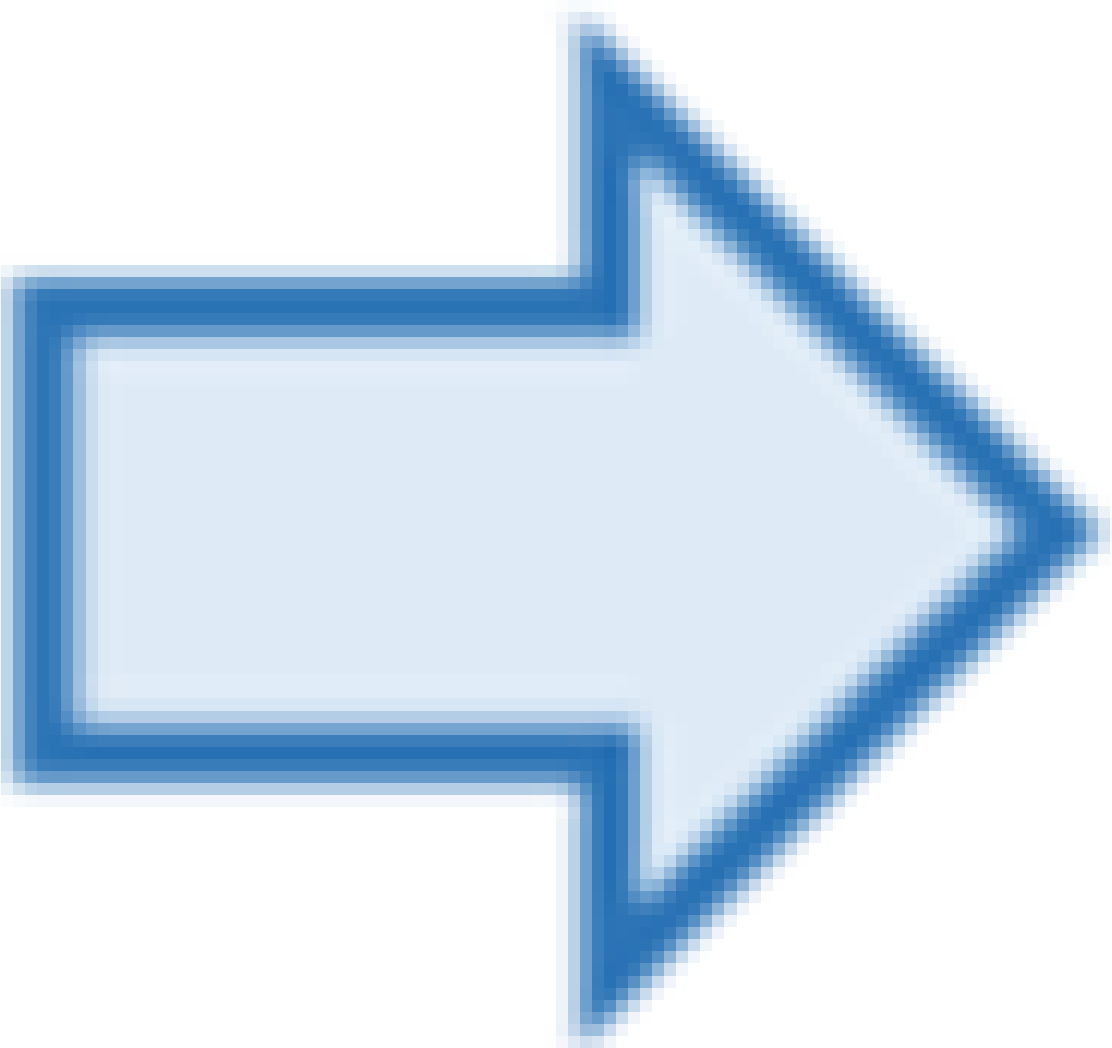

T

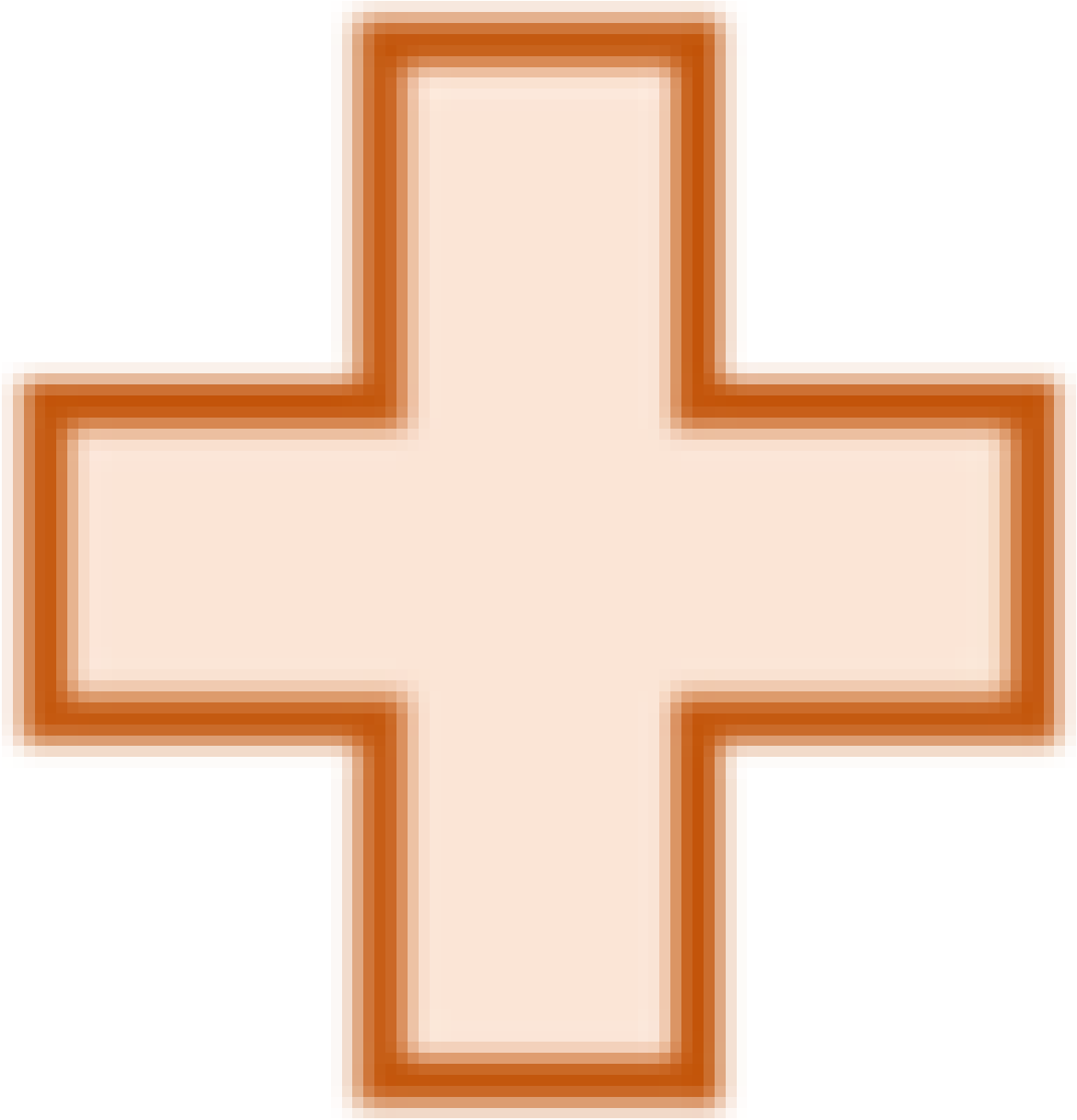