Solve the Snakes

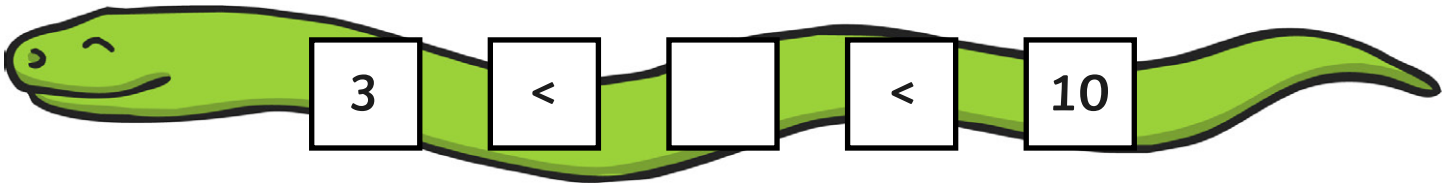

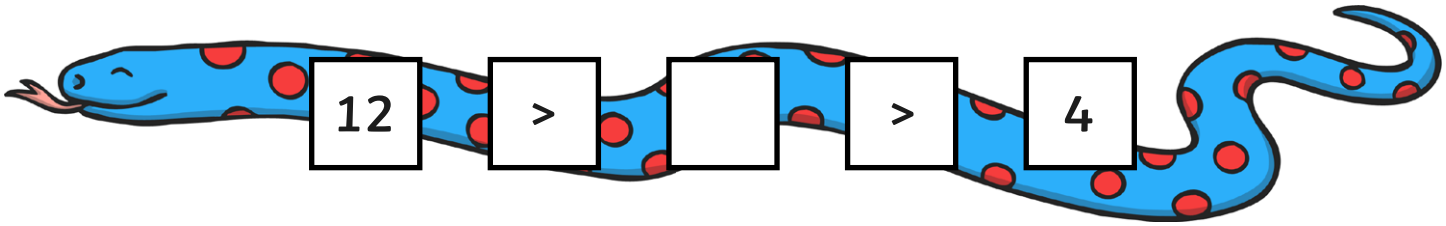

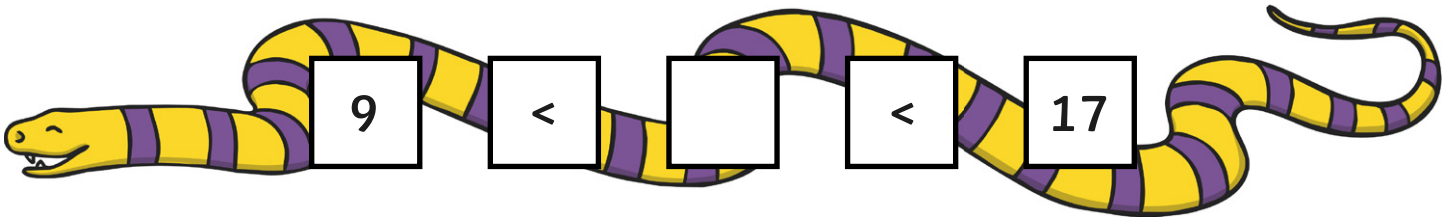

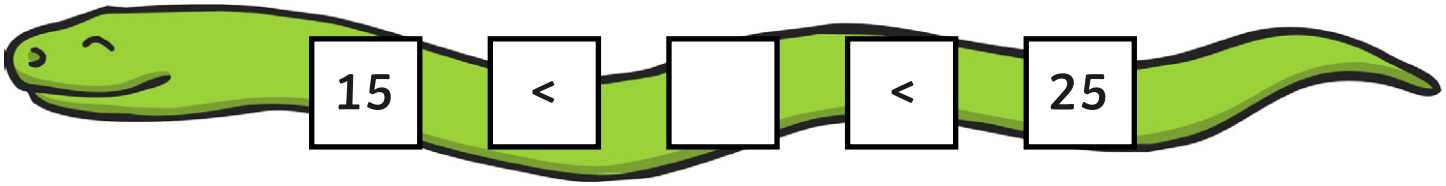

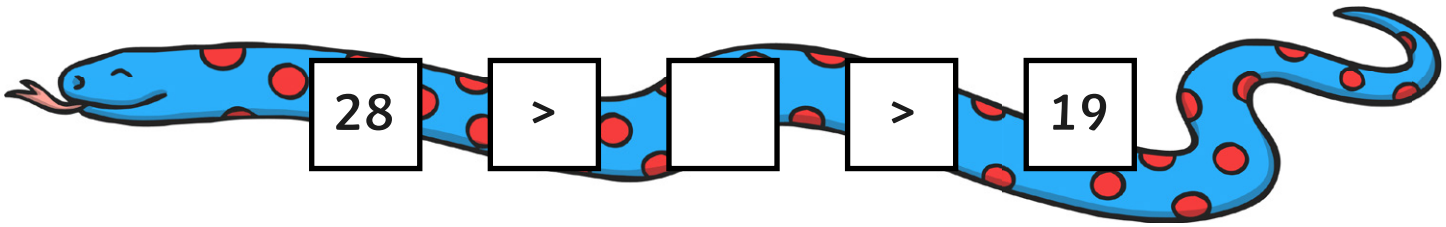

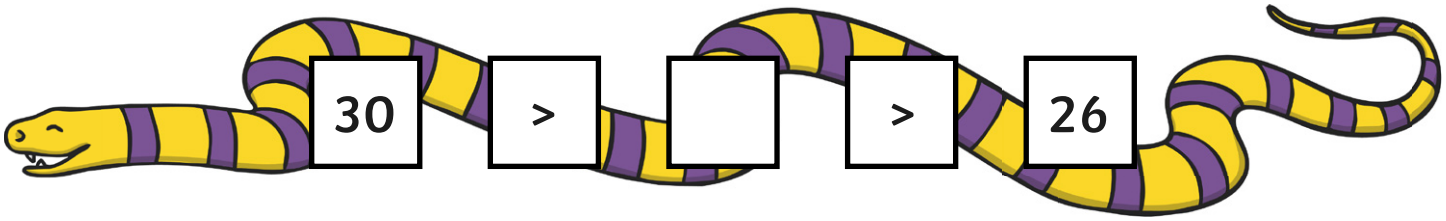

Which numbers could be added to these snakes to make the number sentences correct?

twinkl.co.uk

Solve the Snakes

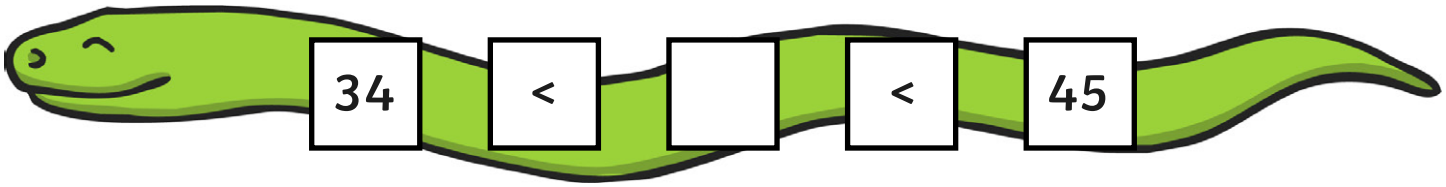

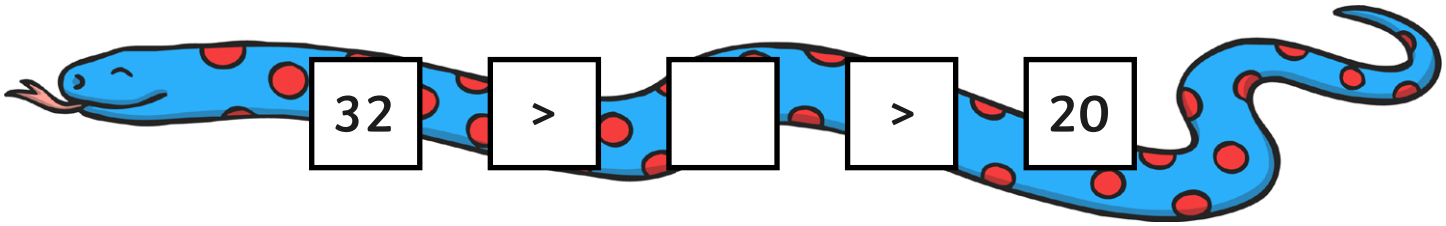

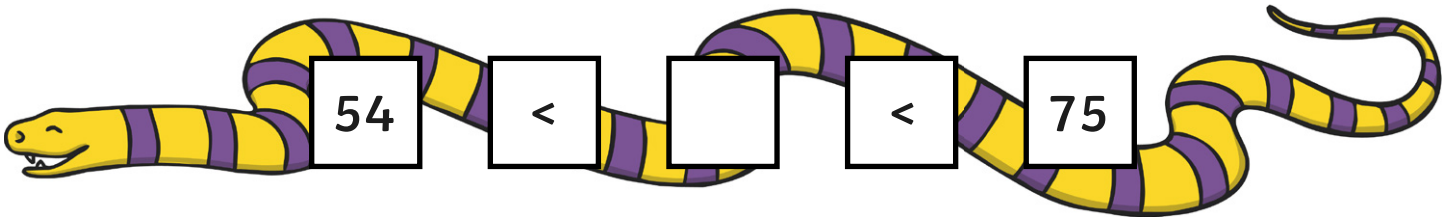

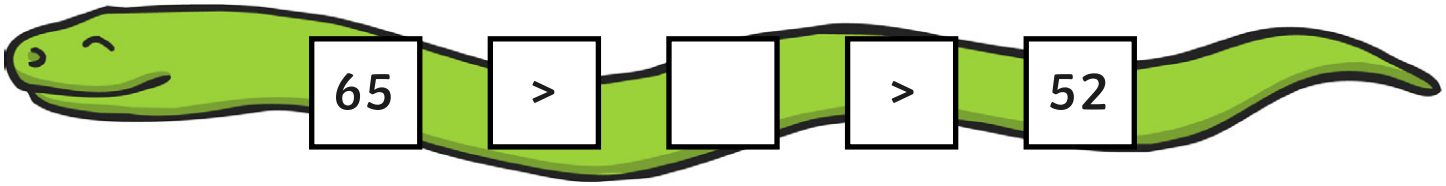

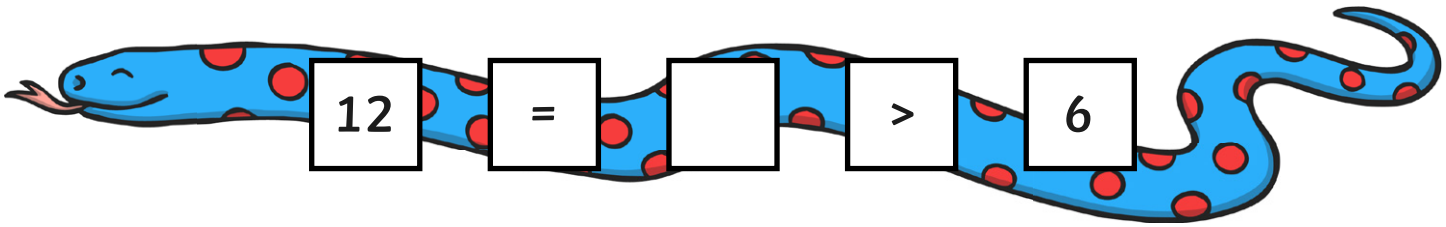

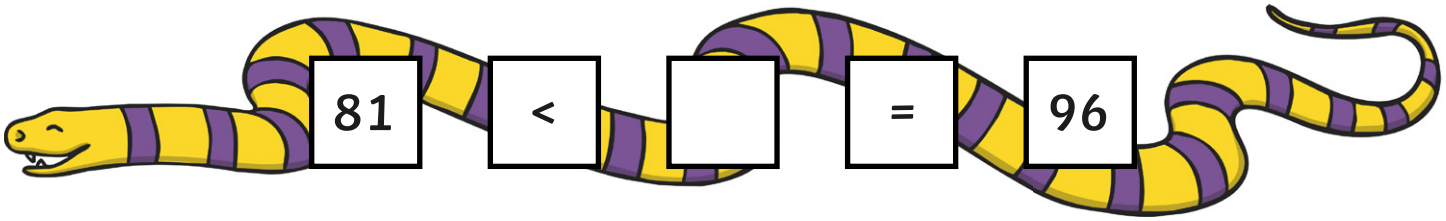

Which numbers could be added to these snakes to make the number sentences correct?

twinkl.co.uk

Solve the Snakes

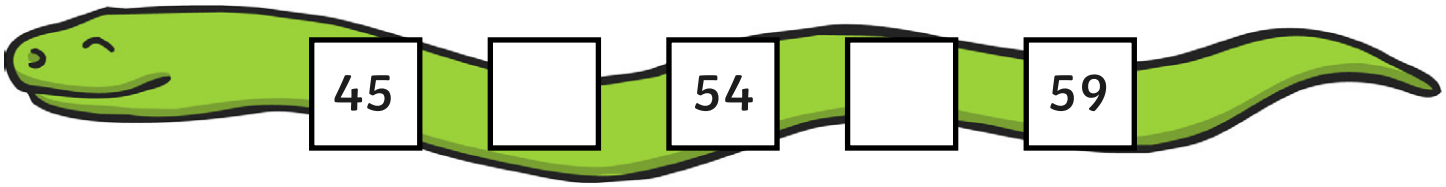

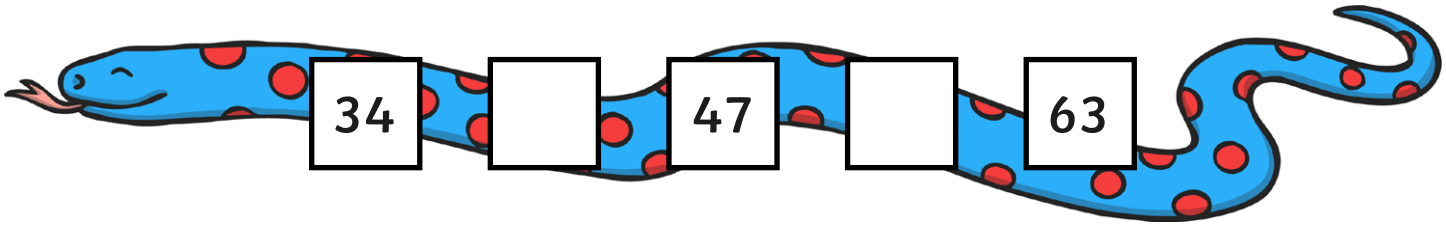

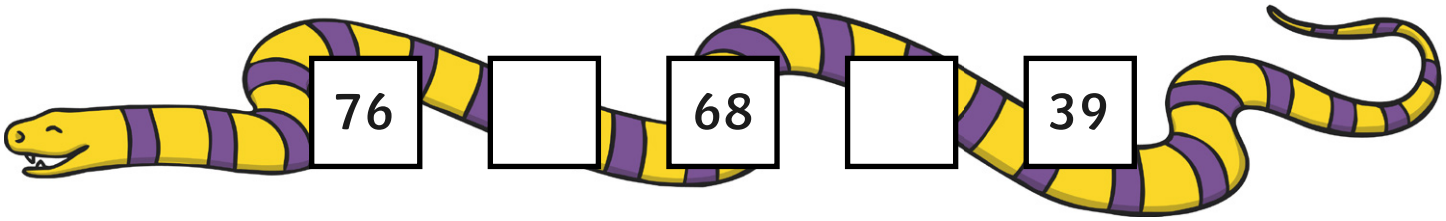

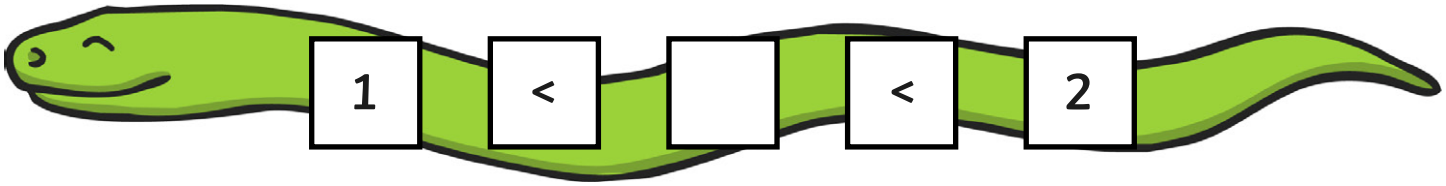

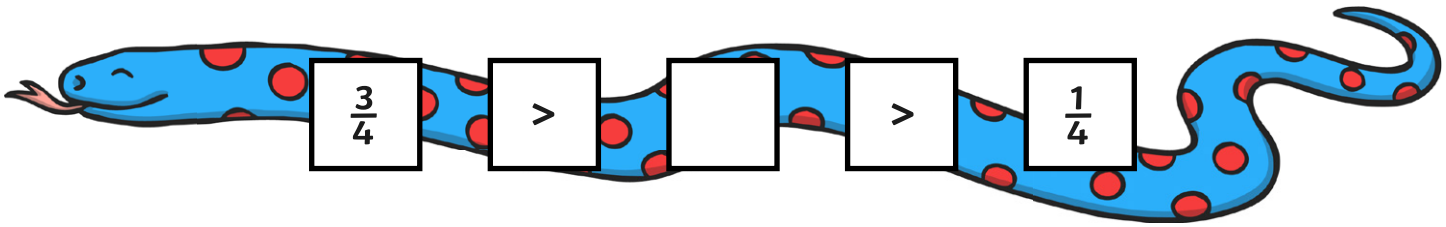

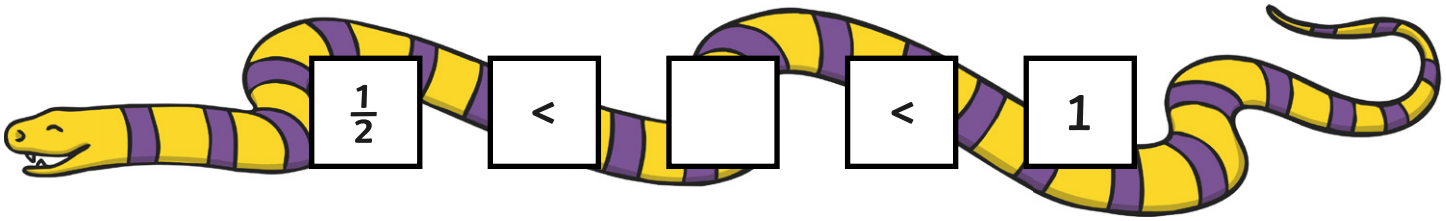

Which numbers could be added to these snakes to make the number sentences correct?

twinkl.co.uk

Solve the Snakes **Answers**

Possible answers include:

1. 4, 5, 6, 7, 8, 9.
2. 11, 10, 9, 8, 7, 6, 5.
3. 10, 11, 12, 13, 14, 15, 16.
4. 16, 17, 18, 19, 20, 21, 22, 23, 24.
5. 27, 26, 25, 24, 23, 22, 21, 20.
6. 29, 28, 27.

Possible answers include:

1. 35, 36, 37, 38, 39, 40, 41, 42, 43, 44.
2. 31, 30, 29, 28, 27, 26, 25, 24, 23, 22, 21.
3. 55, 56, 57, 58, 59, 60, 61, 62, 63, 64, 65, 67, 68, 69, 70, 71, 72, 73, 74.
4. 64, 63, 62, 61, 60, 59, 58, 57, 56, 55, 54, 53.
5. 12.
6. 96.

Possible answers include:

1. $45 < 54 < 59$.
2. $34 < 47 < 63$.
3. $76 > 68 > 39$.
4. 1.1, 1.2, 1.3, 1.4, 1.5, 1.6, 1.7, 1.8, 1.9, $1\frac{1}{4}$, $1\frac{1}{2}$, $1\frac{3}{4}$ or any other suitable answer.
5. $\frac{2}{4}, \frac{1}{3}, \frac{1}{2}$ or any other suitable answer.
6. $\frac{3}{4}$