Tuesday 7th May 2024

MPI: recognising 2D shapes

Shape	Shape name	Classroom	Outside	Lunch hall
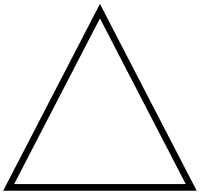				
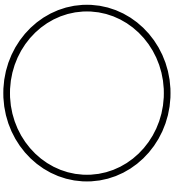				
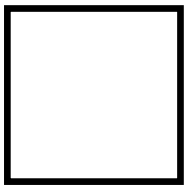				
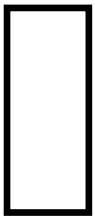				
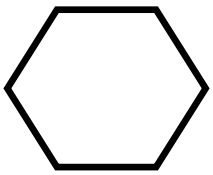				
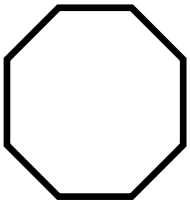				

Thursday 9th May 2024

MPI: counting vertices on 2D shapes

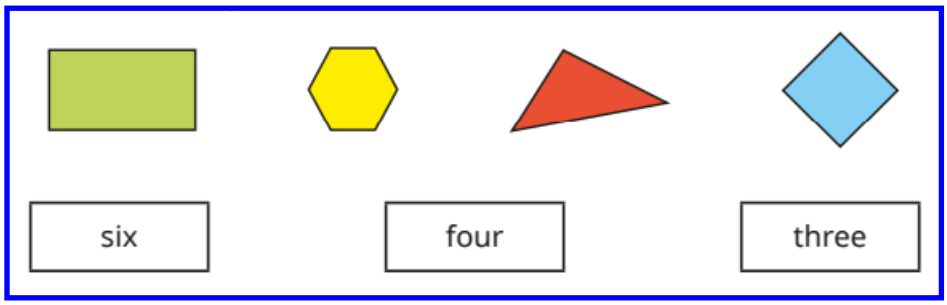

Which shapes have 7 vertices?

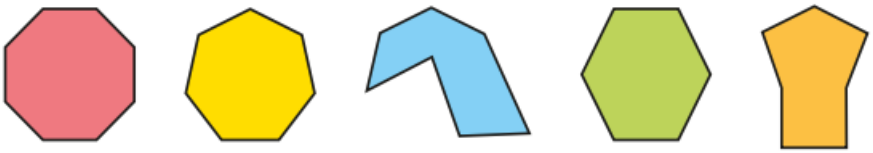

Complete the sentences.

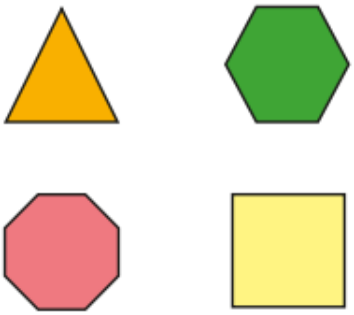

The triangle has _____ vertices.

The hexagon has _____ vertices.

The _____ has _____ vertices.

The _____ has _____ vertices.

Is the statement always true, sometimes true or never true?

A square has 4 vertices.

Explain your answer.